Name: _____

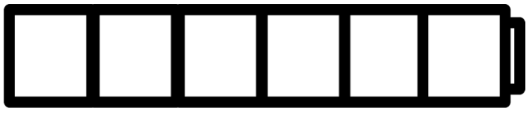

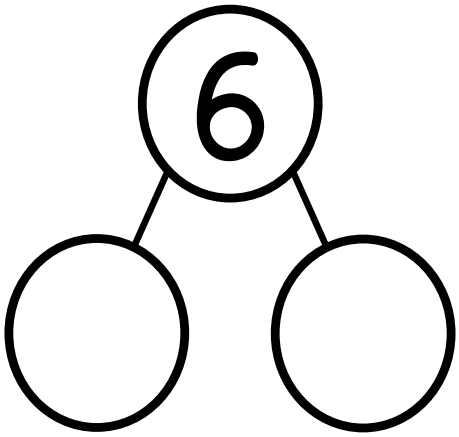

Color 4 cubes green and 2 cubes red. Fill in the number bond.

☐ is ☐ and ☐

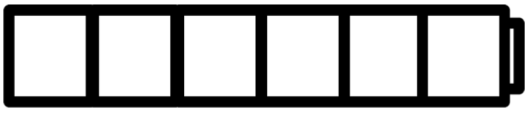

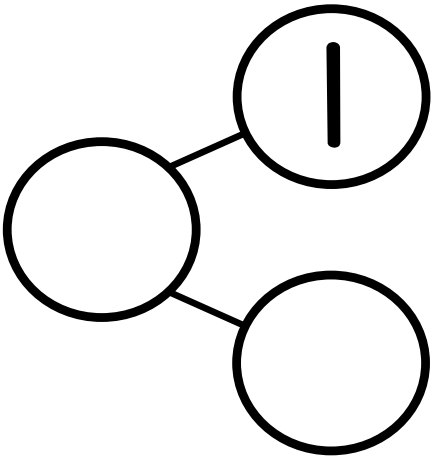

Color 5 cubes blue and 1 cube green. Fill in the number bond.

☐ is ☐ and ☐

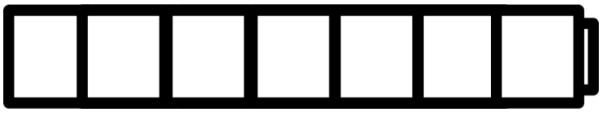

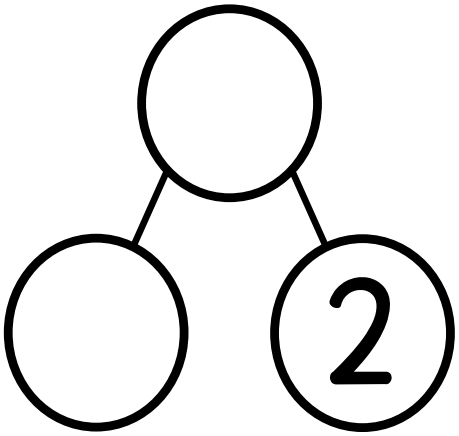

Color 5 cubes red and 2 cubes yellow. Fill in the number bond.

☐ is ☐ and ☐

Name: _____

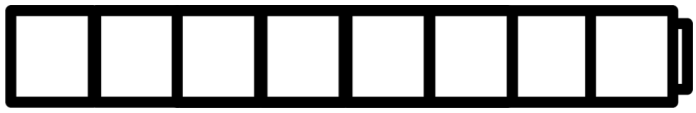

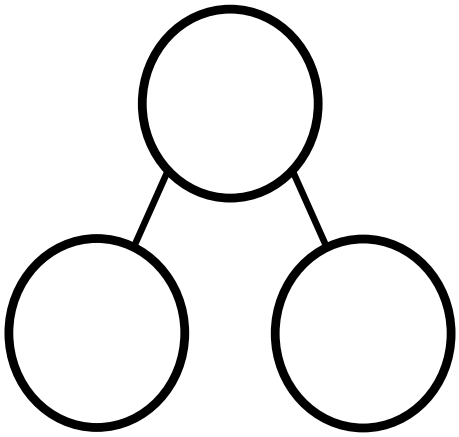

Color 5 cubes yellow and 3 cubes green. Fill in the number bond.

☐ is ☐ and ☐

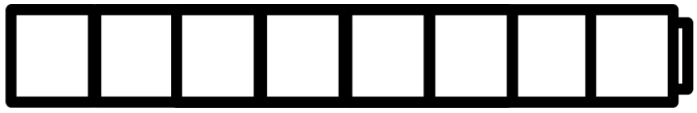

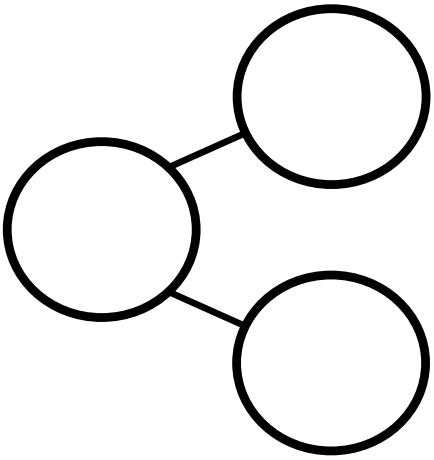

Color 4 cubes blue and 4 cubes green. Fill in the number bond.

☐ is ☐ and ☐

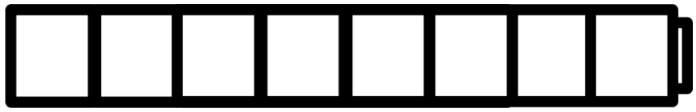

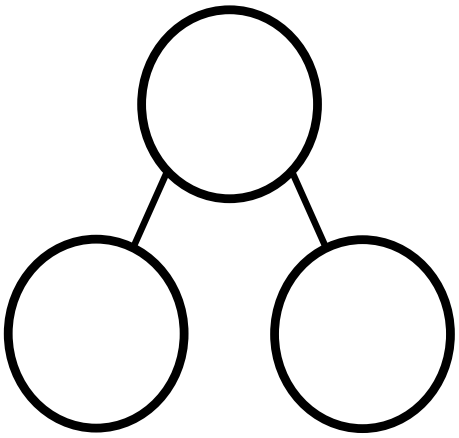

Color 7 cubes green and 1 cube yellow. Fill in the number bond.

☐ is ☐ and ☐

Name: _____

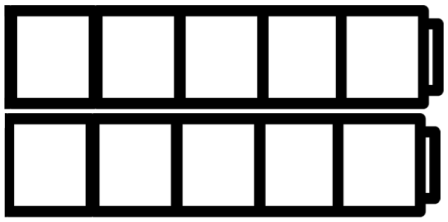

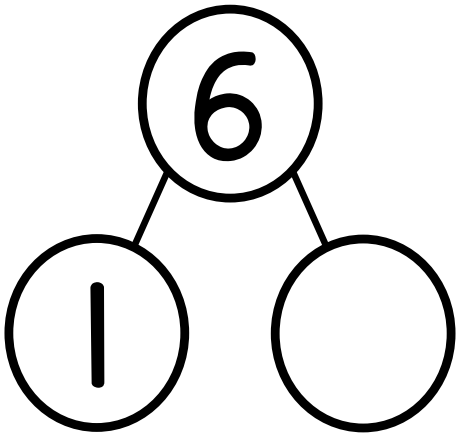

In the first row, color 5 cubes yellow.

In the second row, color 1 cube green.

6 is ☐ and 1 more

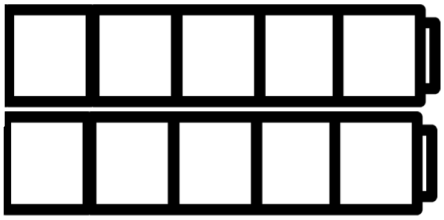

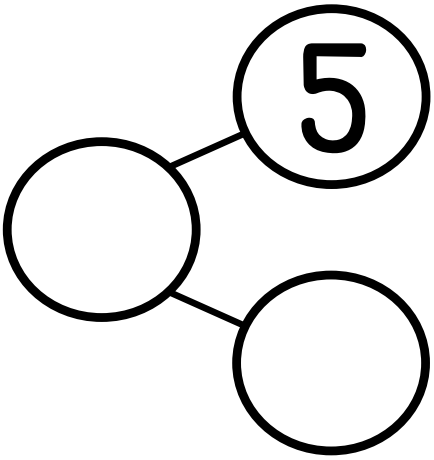

In the first row, color 5 cubes yellow.

In the second row, color 2 cubes green.

☐ is 5 and ☐ more

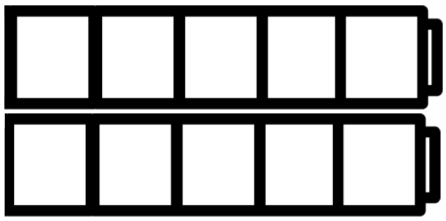

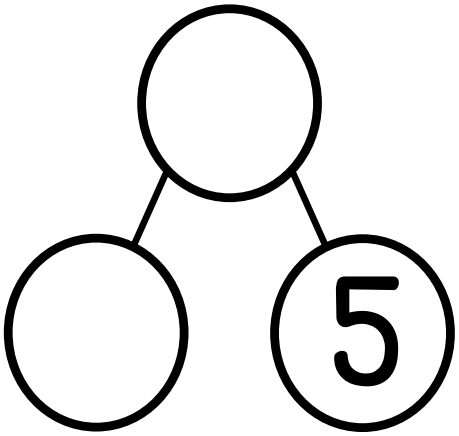

Color 8 cubes. Complete the number bond and math sentence.

☐ is 5 and ☐ more

Name: _____

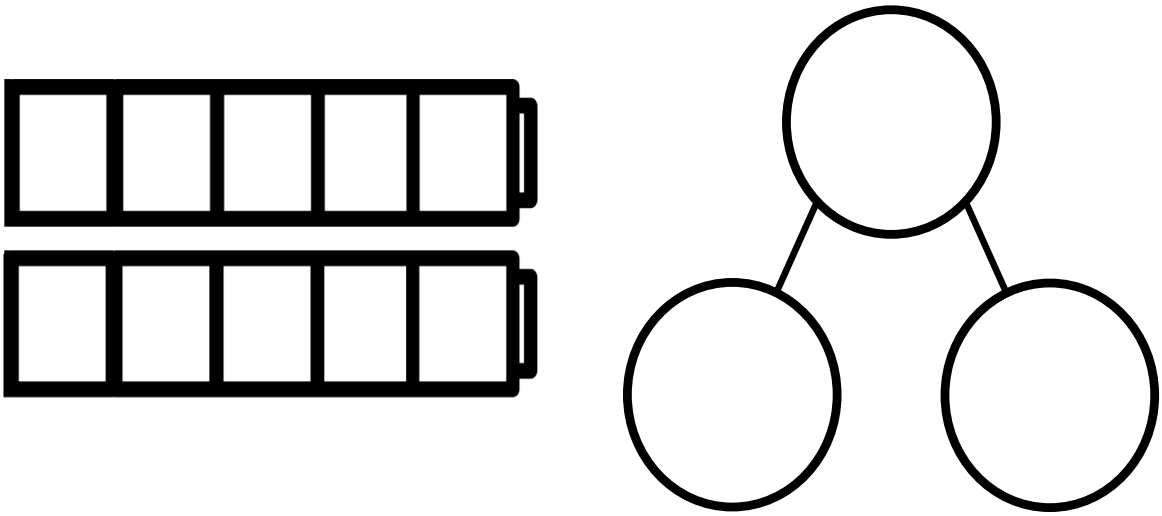

Color the cubes to match the number bond.

☐ is ☐ and ☐ more

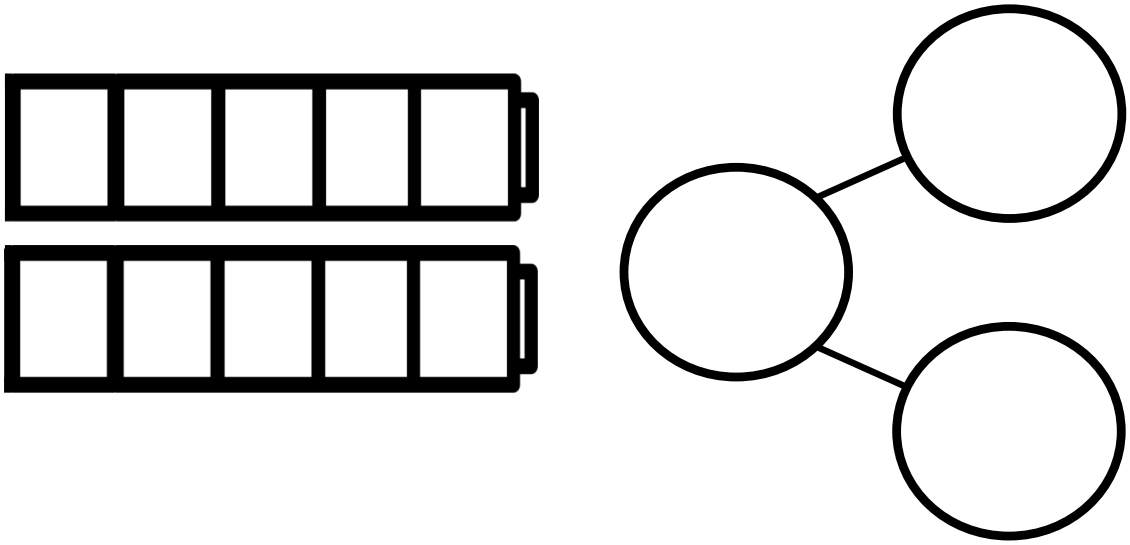

Color the cubes to match the number bond.

☐ is ☐ and ☐ more

Name: _____

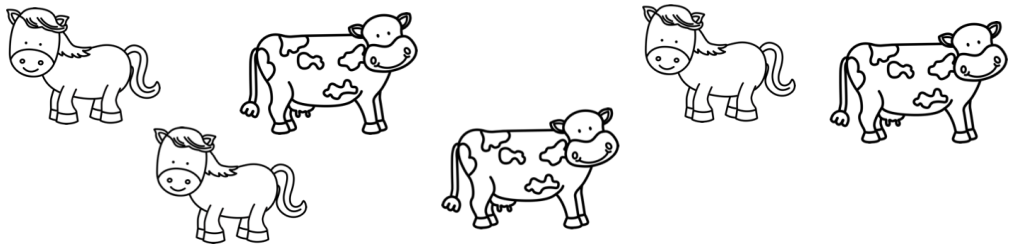

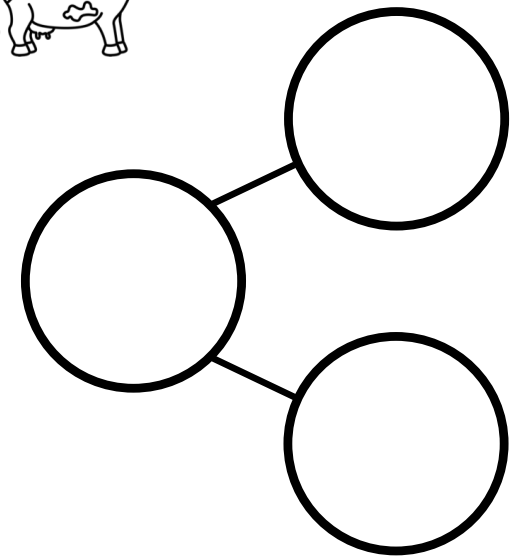

There are 6 animals. There are 3 horses and 3 cows. Fill in the number sentences and the number bond.

☐ is ☐ and ☐

☐ = ☐ + ☐

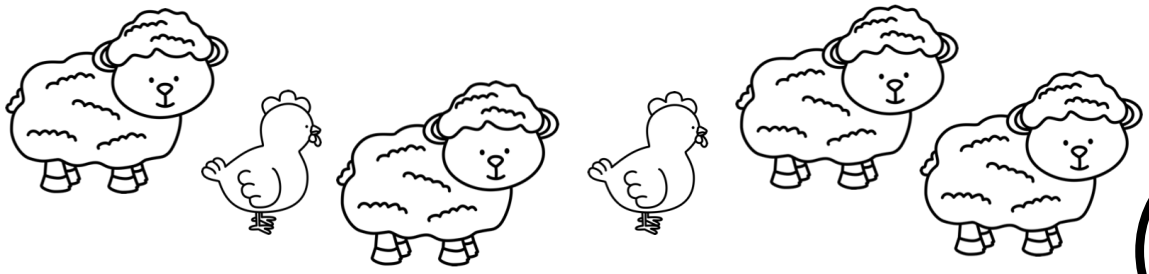

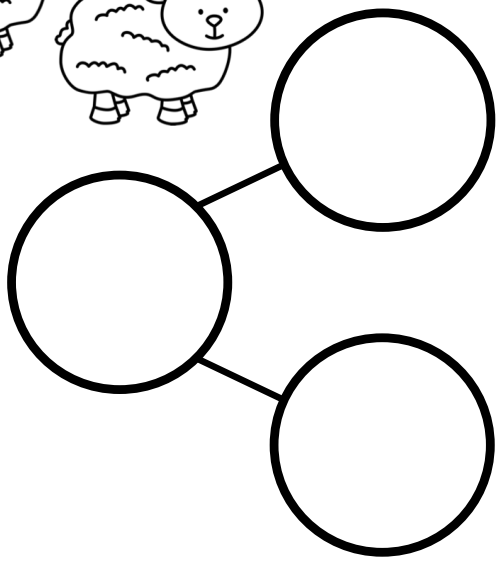

There are 4 sheep and 2 chickens. All 6 animals are going into the barn. Fill in the number sentence and the number bond.

☐ is ☐ and ☐

☐ = ☐ + ☐

Name: _____

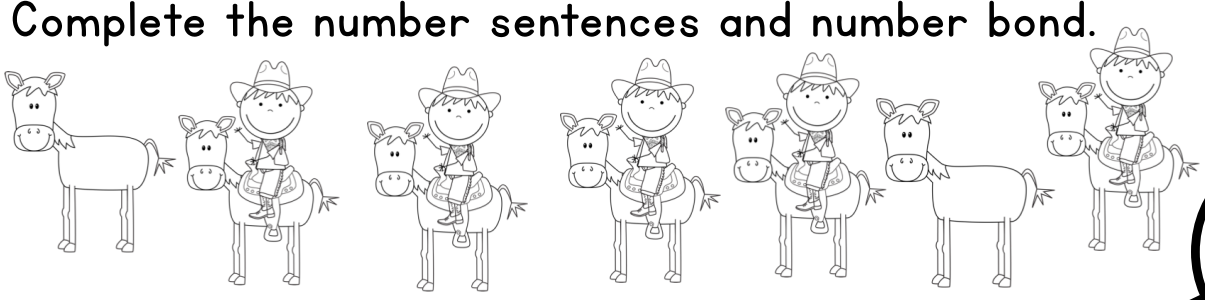

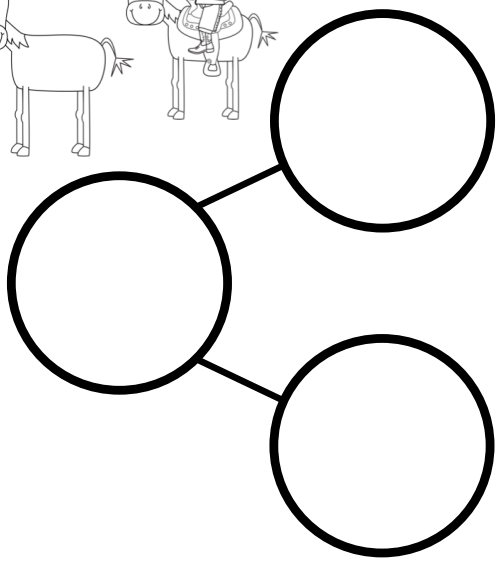

There are 7 horses. 5 horses have riders. 2 horses do not.

Complete the number sentences and number bond.

☐ + ☐ = ☐

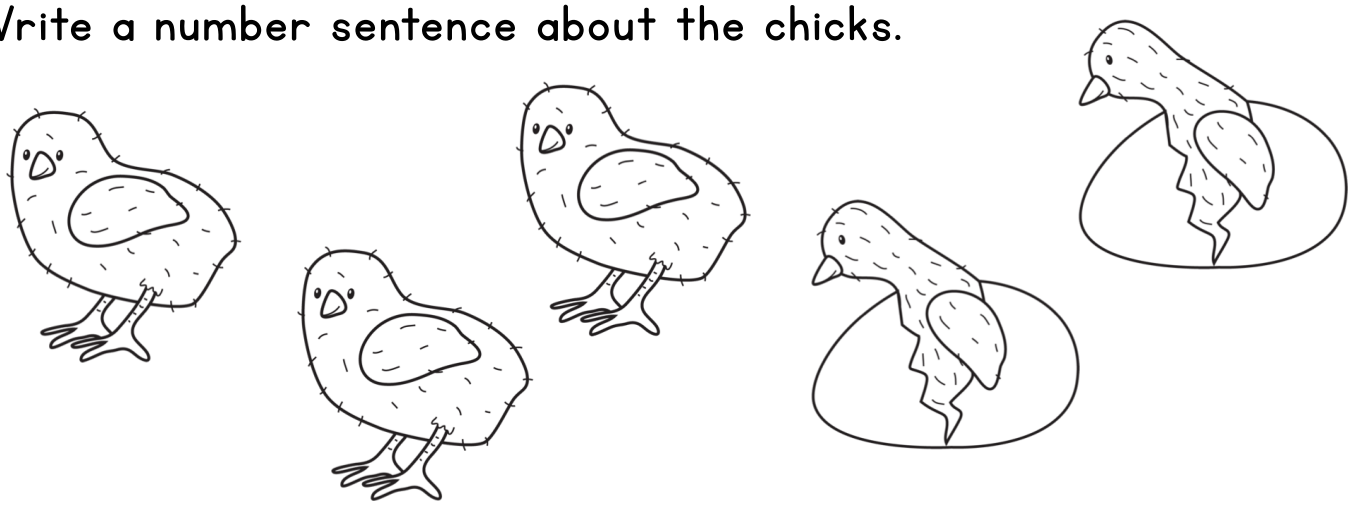

There are 7 chicks. 3 have hatched and 4 are still hatching.

Write a number sentence about the chicks.

☐ = ☐ + ☐

Name: _____

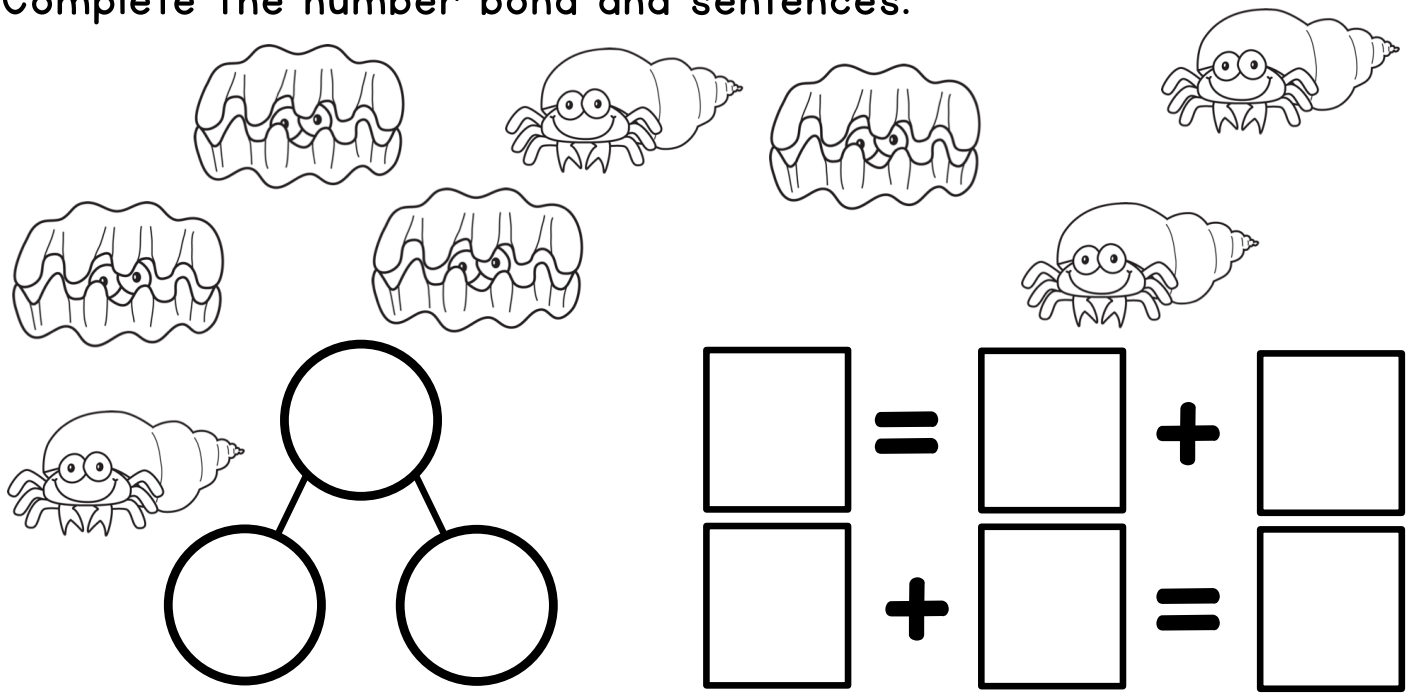

There are 8 sea creatures. 4 are clams and 4 are hermit crabs.
Complete the number bond and sentences.

☐ = ☐ + ☐

☐ + ☐ = ☐

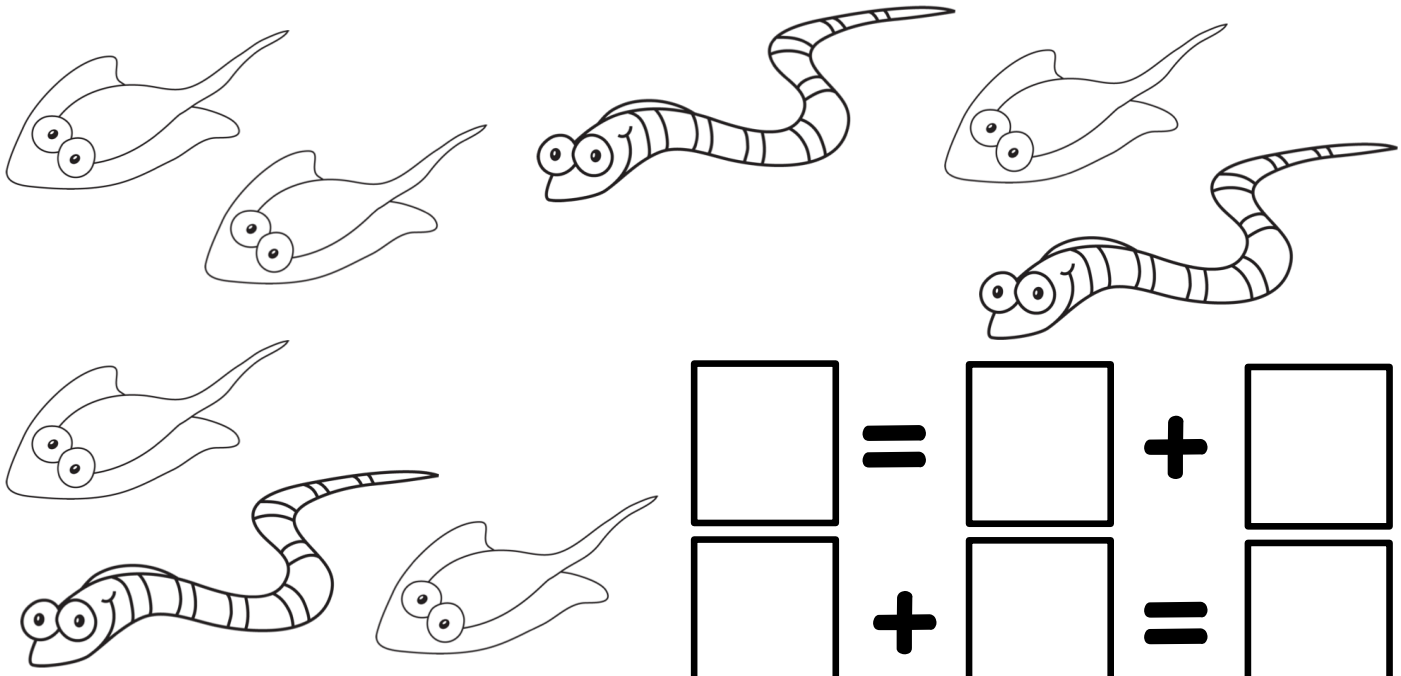

There are 8 sea creatures. 5 are sting rays and 3 are eels.
Complete the number bond and sentences.

☐ = ☐ + ☐

☐ + ☐ = ☐